Subtraction

Name:

Count, cross out, and write the answer.

3-1 = 2

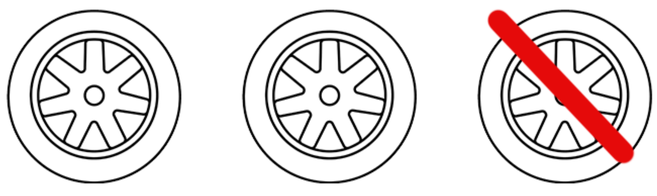

5-2=

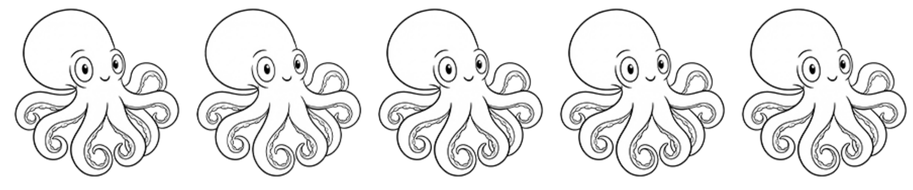

4-3=

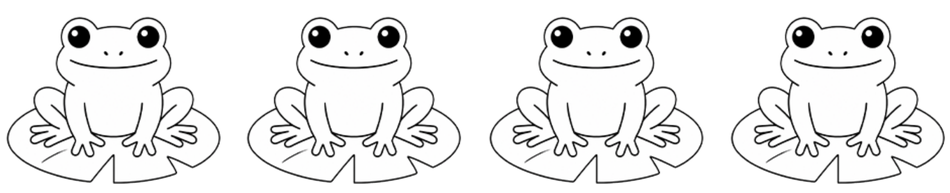

5-5=

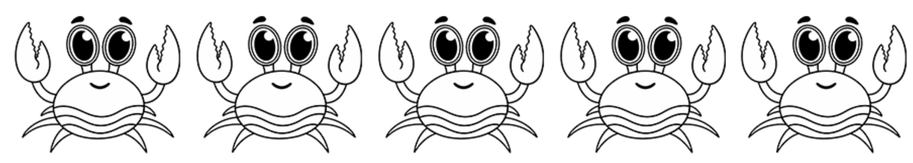

4-2=

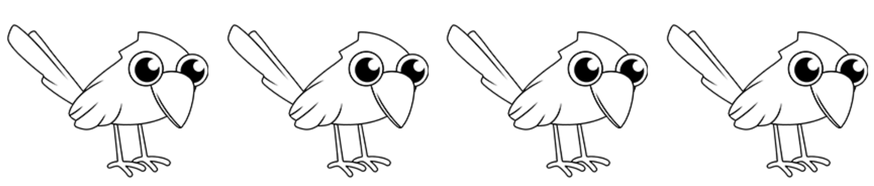

5-1 =

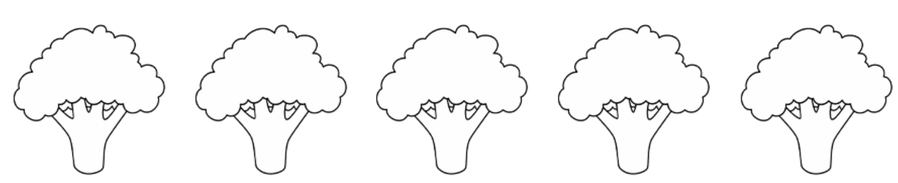

wonjokids ©Upily. All rights reserved.

Scan the QR Code for more content.